Cell Cycle and Cell Division

Set – 1

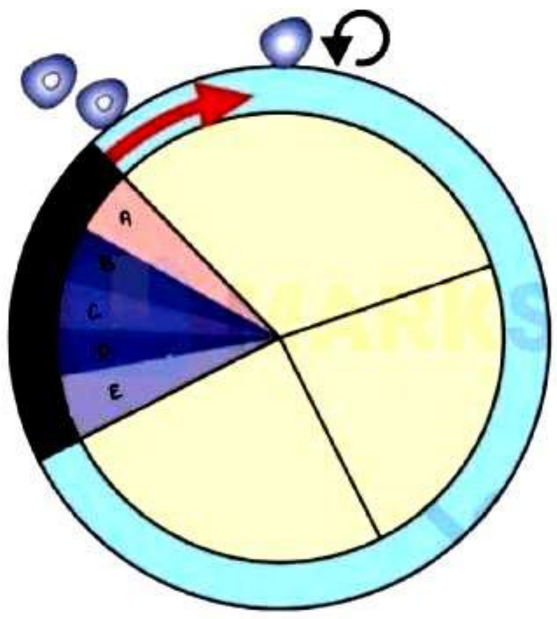

Q1. Select the correct labelling of the diagram as A, B, C, D and E respectively.

A. Cytokinesis, Telophase, Anaphase, Metaphase, Prophase
B. Telophase, Anaphase, Metaphase, Prophase, Cytokinesis
C. Interphase, Anaphase, Metaphase, Prophase, Cytokinesis
D. Anaphase, Metaphase, Prophase, Interphase, Cytokinesis

Ans. (A)

Q2.

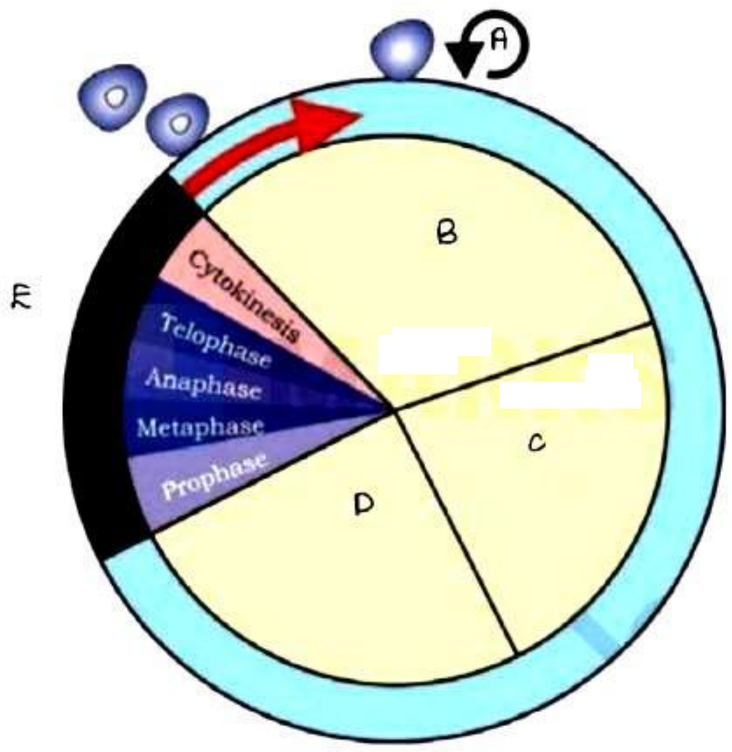

Select the correct labelling of the diagram as A, B, C, D and E respectively.

A. G0, G1, G2, S and M Phase
B. G0, G1, G2, S and Interphase
C. G0, G1, S, G2 and M Phase
D. G0, G1, S, G2 and Interphase

Get More Learning Materials Here : CLICK HERE www.studentbro.in

Ans. (C)

Set – 2

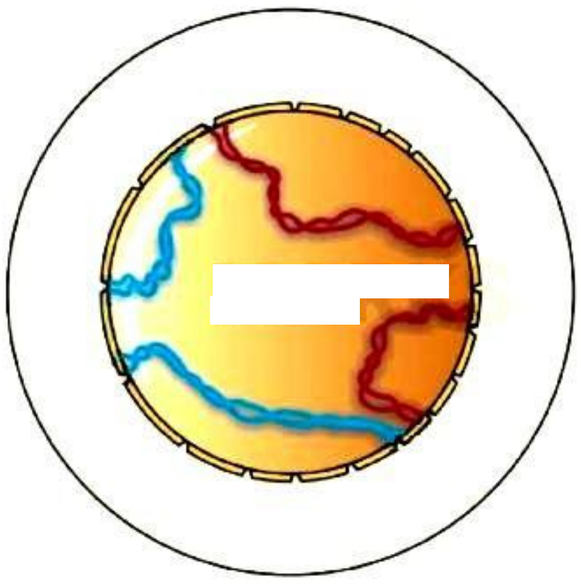

Q1. Select the correct name of the given figure.

A. Early Prophase
B. Transition to Metaphase
C. Late Prophase
D. Metaphase

Ans. (A)

Q2.

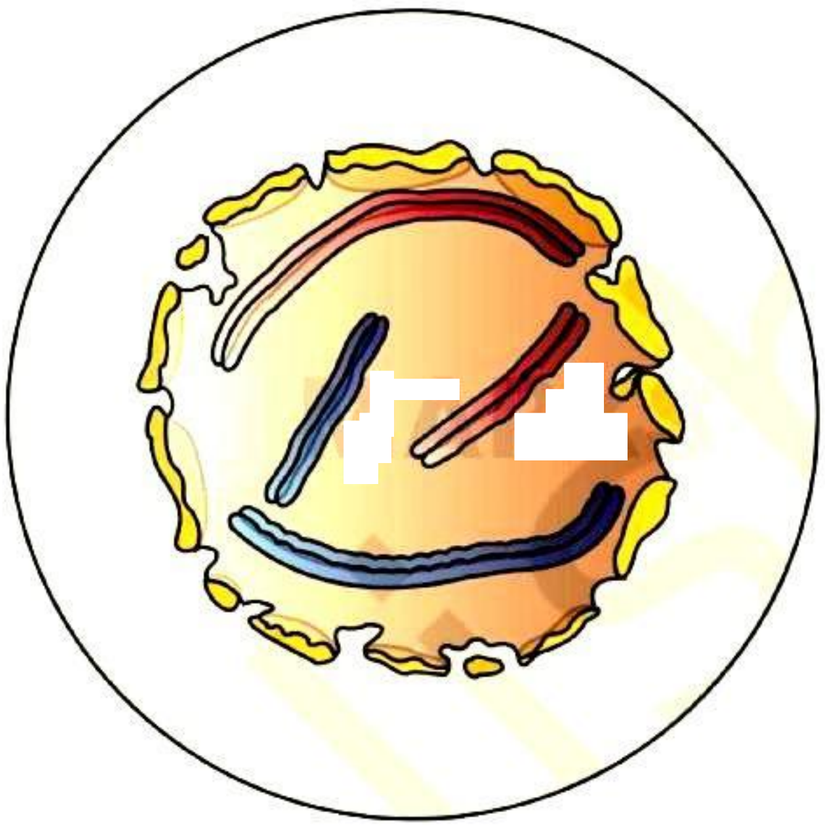

Select the correct name of the given figure.

A. Early Prophase
B. Transition to Metaphase

Get More Learning Materials Here : CLICK HERE www.studentbro.in

C. Late Prophase
D. Metaphase

Ans. (C)

Q3.

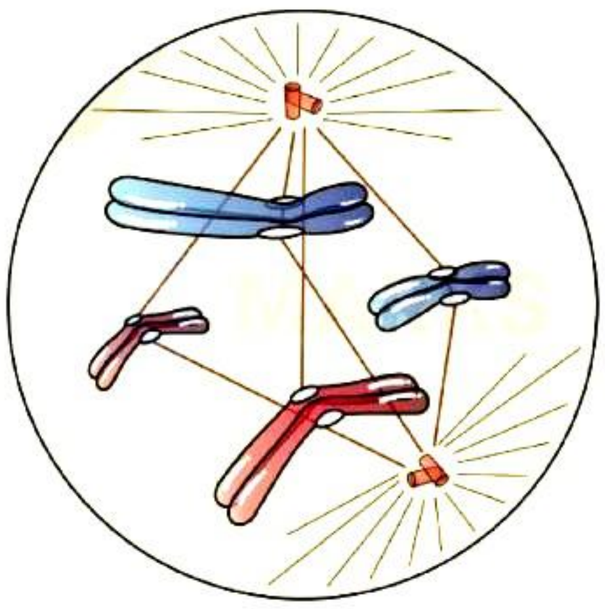

Select the correct name of the given figure.

A. Early Prophase
B. Transition to Metaphase
C. Late Prophase
D. Metaphase

Ans. (B)

Q4.

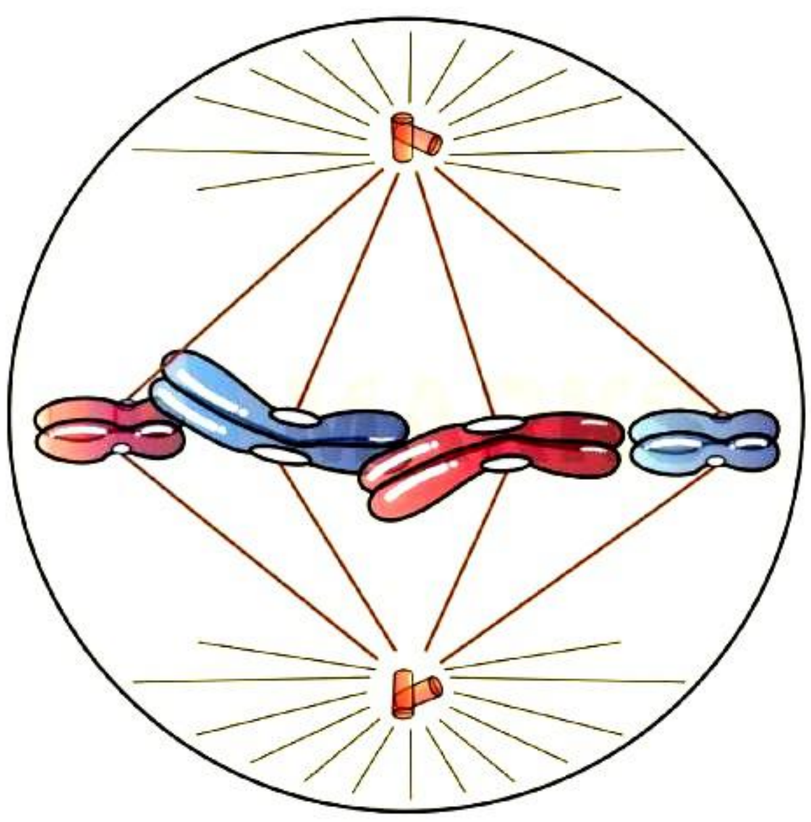

Select the correct name of the given figure.

A. Early Prophase
B. Transition to Metaphase
C. Late Prophase
D. Metaphase

Get More Learning Materials Here : CLICK HERE www.studentbro.in

Ans. (D)

Q5.

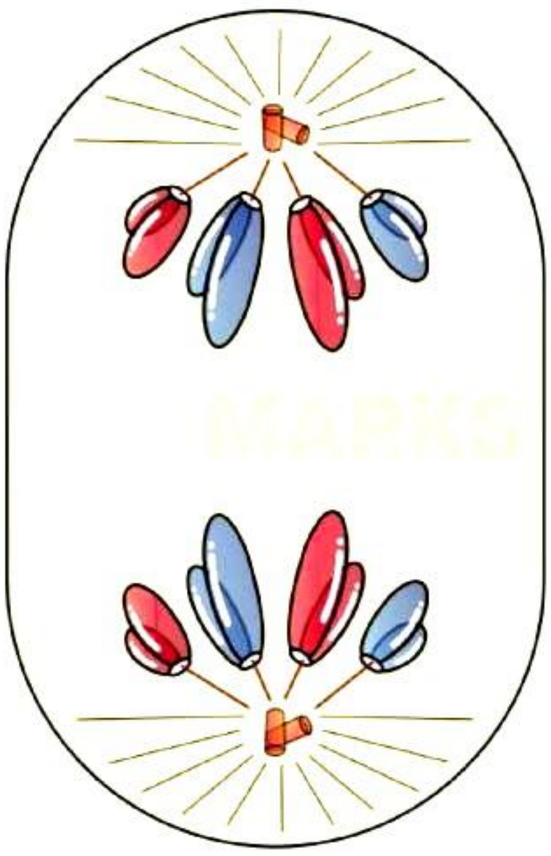

Select the correct name of the following figure.

A. Metaphase
B. Anaphase
C. Telophase
D. Interphase

Ans. (B)

Q6.

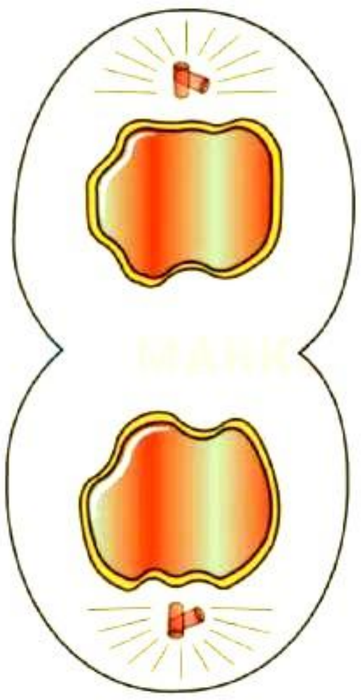

Select the correct name of the following figure.

A. Metaphase
B. Anaphase
C. Telophase
D. Interphase

Get More Learning Materials Here : CLICK HERE www.studentbro.in

Ans. (C)

Q7.

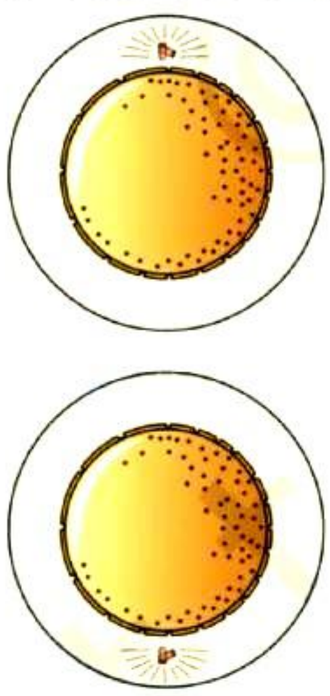

Select the correct name of the following figure.

A. Metaphase
B. Anaphase
C. Telophase
D. Interphase

Ans. (D)

Set – 3

Q1.Select the correct labelling of the diagram as A, B, C, D respectively.

A. Prophase I, Metaphase I, Anaphase I, Telophase I
B. Anaphase I, Telophase I, Prophase I, Metaphase I
C.Prophase I, Anaphase I, Telophase I, Metaphase
D. Telophase I, Metaphase, Prophase I, Anaphase I

Ans. (A)

Set – 4

Q1.

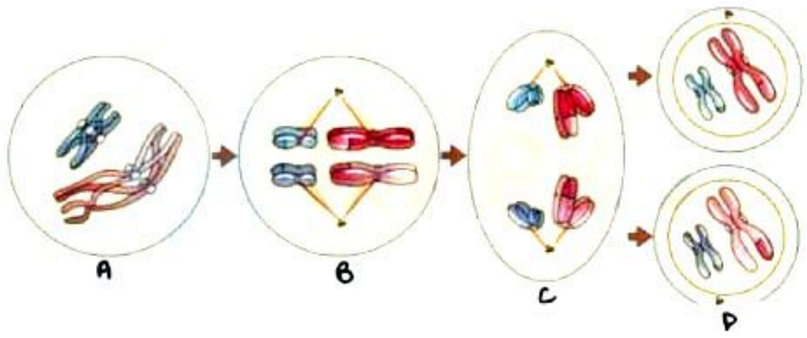

Select the correct name of the following figure.

Get More Learning Materials Here : CLICK HERE www.studentbro.in

A. Stages of Meiosis I
B. Stages of Mitosis I
C. Stages of Meiosis II
D. Stages of Mitosis II

Ans. (A)

Q2.

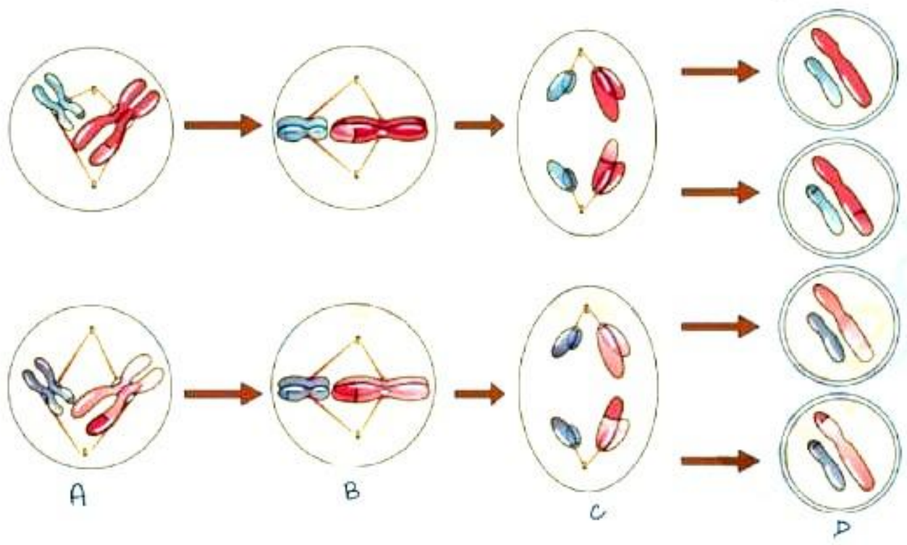

Select the correct labelling of the diagram as A, B, C, D respectively.

A. Prophase II, Metaphase II, Anaphase II, Telophase II
B. Anaphase II, Telophase II, Prophase II, Metaphase II
C. Prophase I, Anaphase I, Telophase I, Metaphase
D. Telophase I, Metaphase, Prophase I, Anaphase I

Ans. (A)

Get More Learning Materials Here : CLICK HERE www.studentbro.in